A. Add.

1.

	H	T	O
	1	1	
	1	2	6
+	6	7	4
	8	0	0

2.

	H	T	O
	1	1	
	3	5	5
+	4	5	6
	8	1	1

3.

	H	T	O
	1	1	
	5	9	6
+	2	3	9
	8	3	5

4.

	H	T	O
	1	1	
	3	2	7
+	3	8	6
	7	1	3

B. Add 707 and 196 in your mind and write the answer here. 903

C. Subtract.

1.

	H	T	O
	6	7	4
–	1	7	0
	5	0	4

2.

	H	T	O
	1	2	6
–	1	1	4
	0	1	2

3.

	H	T	O
	9	8	7
–	6	7	4
	3	1	3

4.

	H	T	O
	7	8	9
–	4	7	6
	3	1	3

D. Renuka went to a nearby shop to purchase groceries. She had ₹975 with her and bought all that she wanted for a week. The total bill amount was ₹992. How much more money did Renuka need to pay the bill?

Work out here

Money that Renuka wants to pay the bill =Rs.992-Rs.975 = Rs. 17

E. Subtract.

1.

	H	T	O
		9	14
	6	~~8~~	~~4~~
–	1	7	5
	5	0	9

2.

	H	T	O
		6	12
	7	~~7~~	2
–	3	4	3
	4	2	9

3.

	H	T	O
		6	16
	4	~~7~~	6
–	3	2	8
	1	4	8

4.

	H	T	O
		0	14
	4	~~1~~	~~4~~
–	1	0	5
	3	0	9

F. A tea shop owner earns ₹950 in a day and spends ₹455 on the same day. How much does he save from his earnings?

Work out here

Savings of the tea shop owner = Rs.950-Rs.455 =

$$\begin{array}{r} 950 \\ -455 \\ \hline 495 \end{array}$$